Naam: _____

30 + 12

30

36 + 13

36

25 + 22

25

37 + 41

37

16 + 23

16

© MeesterJoep.nl

60 + 34

60

51 + 18

51

42 + 37

42

26 + 63

26

54 + 33

54

© MeesterJoep.nl